Hoksaajan pulmalliset kevätpörräilyt
Vastauskortit

1

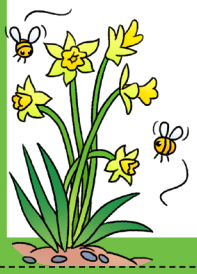

42 15 17 4 = 40

2

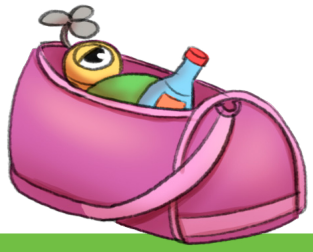

Vastaus: _____

3

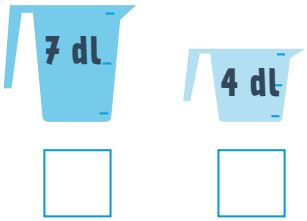

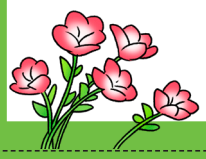

4

21 km

52 km

90 km

5

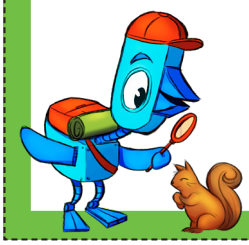

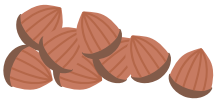

Vastaus: _____

6

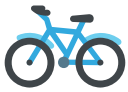 = _____

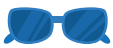 = _____

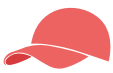 = _____

Oivaltaja

7

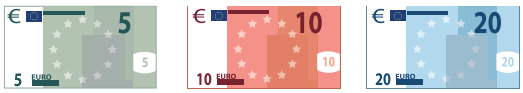

8

8 4 2 8 = 8

9

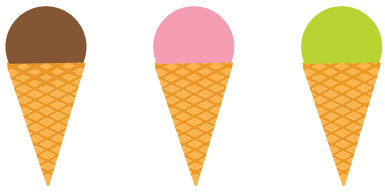

10

 = _____

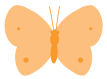 = _____

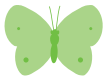 = _____

11

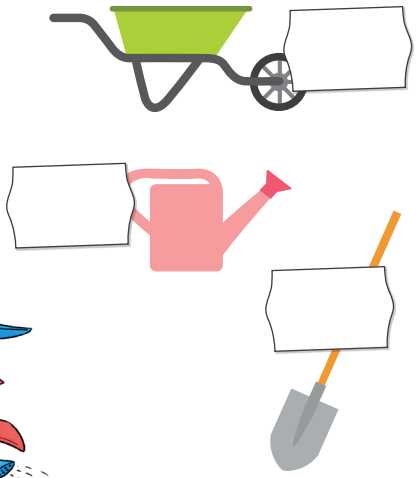

12

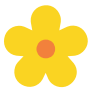 = _____

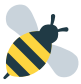 = _____

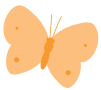 = _____